VLW PAPER (J&K Service Selection Board Aspirants) fb***

1. Kiran Baliyan won which medal in which game at the Asian Games 2023?
   A) Gold, Weight Lifting
   B) Silver, Shot put
   C) Bronze, Shot put
   D) Bronze, weight lifting

Fb J&K Service Selection Board Aspirants

2. Who is the military commander of Hamas's military wing during the Israel-Hamas 2023 conflict?
   A) Mohammed Deif
   B) Ismail Haniyeh
   C) Yahya Sinwar
   D) Ayman Nofal

3. Arrobot, which has developed Unmanned Guided Vehicle (UGV) for the Indian armed forces, is
   A) A French company
   B) A Russian startup
   C) A startup incubated by IIT Bombay
   D) A joint-venture startup based in Hyderabad

4. Which of the following passes is located in Jammu and Kashmir Union Territory?
   A) Banihal Pass
   B) Changla Pass
   C) Fotu La Pass
   D) Khardung La Pass

5. Which of the following states does not share boundaries with other countries?
   A) Uttar Pradesh
   B) Nagaland
   C) Assam
   D) Jharkhand

6. Which of the following state is smallest in terms of area?
   A) Rajasthan
   B) Madhya Pradesh
   C) Maharashtra
   D) Uttar Pradesh

[P.T.O.

Scanned with CamScanner

7. Which of the following is highest milk producing states in India?

A) Rajasthan

B) Gujarat

C) Andhra Pradesh

D) Punjab

8. Which of the following information is **NOT** collected during the census in India?

A) Marital status

B) Educational qualification

C) Salary per month

D) Occupation

9. Last census of India was conducted in

A) Feb 2011

B) March 2014

C) Feb 2021

D) Feb 2023

10. Which of the following was **NOT** ruler of Jammu and Kashmir?

A) Aurangzeb

B) Maharaja Ranjit Singh

C) Maharaja Gulab Singh

D) Queen Victoria

11. Which one of the following is highest mountain range in Jammu and Kashmir?

A) Zanskar Range

B) Nanga Parbat Range

C) Nun Kun Range

D) Amarnath Mountain

12. Which of the following is largest lake in Jammu and Kashmir with respect to area ?

A) Wular Lake

B) Dal Lake

C) Anchar Lake

D) Romushi

Fb J&K Service Selection Board Aspirants

Scanned with CamScanner

13. Which of the following is the highest Maize producing state of India?
A) Rajasthan
B) Madhya Pradesh
C) Jammu and Kashmir
D) Karnataka

14. Which of the following is a district in Jammu and Kashmir Union Territory?
A) Kargil
B) Reasi
C) Gulmarg
D) Pahalgam

15. Which of the following statement is true regarding sowing of wheat in Jammu and Kashmir and Ladakh?
A) Wheat is sown in Oct-Nov in Kashmir and in May in Ladakh
B) Wheat is sown in May in Kashmir and not sown in Ladakh
C) In both Ladakh and Kashmir, wheat is sown in May
D) What is not sown in both, Ladakh and Kashmir

16. Which among the following don't come under the purview of Right to Education?
A) Government Schools
B) Private Schools
C) Madrasas
D) Government schools funded by Private Funds

17. Which of the following constitution amendment gave one third reservations to women at panchayat level?
A) 73rd
B) 106th
C) 103rd
D) 31st

18. Which of the following goods is covered under the GST bill?
A) Cooking gas
B) Liquor
C) Petrol
D) Diamonds

Scanned with CamScanner

19. A private university named "Kaushal University" is assessable under the income tax act as

A) A individual

B) An artificial juridical person

C) A local authority

D) None of these

20. Which of the following is **NOT** the responsibility of a panchayat secretary?

A) Recording participation and discussion during meetings of panchayat and gram sabha

B) Maintains the village funds-collection and disbursal

C) Helps in implementation of resolution of panchayat and gram sabha

D) Responsible for conducting election and vote counting

21. What is the minimum requirement on the number of meetings to be conducted by gram panchayat in Jammu and Kashmir.

A) At least once a week

B) At least once a month

C) At least once in six months

D) At least once in a year

22. According to 2011 census, what is average literacy rate in the state of Jammu and Kashmir

A) Less than 65%

B) More than 65% but less than 70%

C) More than 70% and less than 75%

D) More than 75%

23. In Jammu and Kashmir, maximum number of members in a gram panchayat can be

A) 7

B) 11

C) 15

D) 21

24. Who among the following made **"Bud Musjid"** in Kashmir?

A) Shah Mir

B) Sultan Sikandar

C) Aurangzeb

D) Rinchan

Scanned with CamScanner

25. Managers set targets and decide _____their organization can achieve them.

A) What

B) How

C) Which

D) Because

26. What are you _____ in the kitchen cupboard?

A) Looking in

B) Looking on

C) Looking to

D) Looking for

27. "Man proposes, _____ disposes". Fill in the blank space in this saying with any one of the following words -

A) Woman

B) God

C) Young girl

D) Goddess

28. She _____ the best apples from the basket.

A) Choose

B) Chose

C) Was chosen

D) Choosing

29. We _____ at the party

A) Enjoyed ourself

B) Enjoyed ourselves

C) Played with

D) Enjoyed

30. Choose the correctly spelt word

A) Comittee

B) Committe

C) Comitteee

D) Committee

Scanned with CamScanner

31. Which one is the correct sentence?

A) Mumps is common among children.
B) Mumps are common among children.
C) Mumps is common between children.
D) Mumps are common between children.

32. The sergeant asked him to come to the Police station -
Which one is the correct answer?

A) Between 4 PM to 5 PM.
B) Between 4 PM and 5 PM.
C) Between 4 PM or 5 PM.
D) Between 4 PM till 5 PM.

33. Which one is the correct sentence ?

A) He who speaks the truth, everybody loves him.
B) Everybody loves him who speaks the truth.
C) Everybody who loves him speaks the truth.
D) Everybody whom he loves speaks the truth.

34. A great man said, "If you can't fly, then run, if you can't run, then walk, if you can't walk then crawl, but whatever you do, you have to keep _____" In this quote, emphasis is on -

A) Flying.
B) Running.
C) Moving.
D) Crawling.

35. The correct form of the sentence "Did they not know who was he and where did he come from?" will be -

A) Did they not know who was he and where he came from?
B) Did they not know who he was and where did he come from?
C) Did they not know who he was and where he came from?
D) Did not they know who he was and where he came from?

36. Choose the right word from below to fill in the blank in the following sentence -
"The President gave _____ to the bill."

A) Accent.
B) Ascent.
C) Assent.
D) Ascend

Scanned with CamScanner

37. "The wise man advised us not to hate the poor". Replace the word 'hate' in the sentence with one of the following expressions:
A) Look down.
B) Look against.
C) Look down upon.
D) Look down against.

38. Fill in the blank in the sentence "He studied hard lest he _____ fail" with an appropriate preposition from the following -
A) would
B) should
C) could
D) might.

39. "What you told is Greek to me", In this sentence, the word 'Greek' means -
A) The language of ancient Greece.
B) The language of medieval Greece.
C) The language of modern Greece.
D) Unknown.

40. Manohar is good_____ Cricket.
A) about
B) in
C) at
D) of

41. Choose the Antonym of the word LOVE.
A) Affection
B) Care
C) Like
D) Hate

42. Sarmistha is afraid_____ spiders.
A) from
B) in
C) about
D) of

43. "He hardly tried for good luck." In this sentence, the word 'hardly' means - Which one is the correct answer?
A) Almost not.
B) Sincerely.
C) In a diligent way.
D) Very seriously

Scanned with CamScanner

44. "Where there is a _____ there is a way." Fill in the blank space in this sentence with any one of the following words -
A) Will
B) Shall
C) Should
D) Would

45. "Yesterday Rahim as well as Karim _____ present in the meeting." Fill in the blank in this sentence with one of the following -
A) Has been
B) Was
C) Had been
D) Were

46. The expression "Think out of the box" means -
A) Come out of the box and then think.
B) Think in a conventional manner.
C) Think in an innovative manner.
D) Think inside the box.

47. Omnivorous animals are those who -
A) Eat all kinds of food.
B) Live on vegetables.
C) Live in water
D) Live in flocks

48. That he would treat me with this kind of misbehaviour was known to me. This sentence is -
A) Fully correct
B) Partially correct
C) Substantially incorrect
D) Incorrect

Questions : (49-57)
Choose the correct option to replace '?'

49. 8, 20, 36, 56, ?
A) 80
B) 100
C) 64
D) 84

50. 1, 8, 4, 27, 9, ?
A) 8
B) 9
C) 64
D) 16

Scanned with CamScanner

51. 9, ?, 18, 28, 27, 21, 36, 14
A) 30
B) 35
C) 23
D) 40

52. APZLT, CQYNR, ERXPP, GSWRN, ?
A) KVIJUJ
B) JUUVK
C) ITVTL
D) KUUVJ

53. RAP, MAP, HOT FUN,?
A) HNE
B) PGI
C) STN
D) CAT

54. CWE, FQH, RDI,?
A) XBZ
B) TGU
C) MCO
D) FUT

55. Flow : River :: Stagnant : ?
A) Rain
B) Stream
C) Pool
D) Canal

56. Rupee : India :: Yen : ?
A) Turkey
B) America
C) Japan
D) China

57. Physician : Treatment :: Judge : ?
A) Punishment
B) Judgement
C) Lawyer
D) Court

Scanned with CamScanner

Questions : (58-60)

In each of the following questions two statements are given and these statements a followed by two conclusions numbered (1) and (2). You have to take the given t statements to be true even if they seem to be at variance from commonly known fac Read the conclusions and then decide which of the given conclusions logically follo from the two given statements, disregarding commonly known facts.

58. **Statements:** Some actors are singers. All the singers are dancers.

Conclusions:

1. Some actors are dancers.
2. No singer is actor.

A) Only (1) conclusion follows

B) Only (2) conclusion follows

C) Either (1) or (2) follows

D) Neither (1) nor (2) follows

59. **Statements:** All the harmoniums are instruments. All the instruments are flut

Conclusions:

1. All the flutes are instruments.
2. All the harmoniums are flutes.

A) Only (1) conclusion follows

B) Only (2) conclusion follows

C) Either (1) or (2) follows

D) Neither (1) nor (2) follows

60. **Statements:** Some mangoes are yellow. Some tixo are mangoes.

Conclusions:

1. Some mangoes are green.
2. Tixo is a yellow.

A) Only (1) conclusion follows

B) Only (2) conclusion follows

C) Either (1) or (2) follows

D) Neither (1) nor (2) follows

Scanned with CamScanner

Questions : (61-63)

In each question below is given a statement followed by two conclusions numbered I and II. You have to assume everything in the statement to be true, then consider the two conclusions together and decide which of them logically follows beyond a reasonable doubt from the information given in the statement.

61. **Statements:** Government has spoiled many top ranking financial institutions by appointing bureaucrats as Directors of these institutions.

Conclusions:

1. Government should appoint Directors of the financial institutes taking into consideration the expertise of the person in the area of finance.
2. The Director of the financial institute should have expertise commensurate with the financial work carried out by the institute.

A) Only (1) conclusion follows
B) Only (2) conclusion follows
C) Either (1) or (2) follows
D) Both (1) and (2) follows

62. **Statements:** Population increase coupled with depleting resources is going to be the scenario of many developing countries in days to come.

Conclusions:

1. The population of developing countries will not continue to increase in future.
2. It will be very difficult for the governments of developing countries to provide its people decent quality of life.

A) Only (1) conclusion follows
B) Only (2) conclusion follows
C) Either (1) or (2) follows
D) Both (1) and (2) follows

63. **Statements:** Prime age school-going children in urban India have now become avid as well as more regular viewers of television, even in households without a TV. As a result there has been an alarming decline in the extent of readership of newspapers.

Conclusions:

1. Method of increasing the readership of newspapers should be devised.
2. A team of experts should be sent to other countries to study the impact of TV. on the readership of newspapers.

A) Only (1) conclusion follows
B) Only (2) conclusion follows
C) Either (1) or (2) follows
D) Neither (1) nor (2) follows

Scanned with CamScanner

64. 'Meat' is related to 'Vegetarian' in the same way as 'Alcohol' is related to _____?

A) Teetotaler
B) Smoker
C) Water
D) Dietician

65. 'Chef' is related to 'Food' in the same way as 'Choreographer' is related to _____?

A) Stage
B) Music
C) Dance
D) Photography

66. Select the option that is related to the third number in the same way as the secon number is related to the first number. 4 : 8 ::25 : ____ ?

A) 100
B) 125
C) 625
D) 75

25×2
50

67. If + means ' ÷ ' - means '+', × means '-' and ÷ means ' ×', then what will be the value o the following expression. 18 ÷ 6 - 27 + 3 × 12 = ?

A) 92
B) 105
C) 95
D) 107

68. Introducing a girl, a boy said, "She is the daughter of the mother of the daughter of my aunt." How is the girl related to the boy?

A) Niece
B) Aunt
C) Cousin
D) Daughter

69. One morning, Manish and Ali were talking to each other face to face at a crossing. If Ali's shadow was exactly to the left of Manish, which direction was Manish facing?

A) East
B) South
C) West
D) North

Scanned with CamScanner

70. Arrange the following words in a logical and meaningful order.

1. Writing
2. Book
3. Seller
4. Idea
5. Feedback
6. Reader

A) 4, 1, 2, 3, 6, 5
B) 4, 1, 2, 6, 3, 5
C) 4, 1, 3, 6, 5, 2
D) 4, 1, 2, 6, 5, 3

71. Arrange the following in a logical and meaningful order.

1. World Cup Semi Final Matches
2. World Cup Finals Match
3. Organizing the World Cup
4. Finalizing the participating teams
5. Winner of the World Cup ?

A) 5 , 2 , 3 , 1 , 4
B) 4 , 1 , 2 , 3 , 5
C) 4 , 3 , 1 , 2 , 5
D) 4 , 1 , 3 , 2 , 5

72. Kedar left home and ran 20 km towards South, then turned right and ran 10 km. He took rest for ten minutes at the same spot and then again turned right and ran 20 km. After this he turned left and ran 20 km to the cricket ground. How many kilometers will he have to run back to reach his home by shortest route?

A) 15 km
B) 20 km
C) 25 km
D) 30 km

73. The angles of the quadrilateral are in Ratio 4: 5: 10 : 11. The angles are given below:

A) 36°, 60°, 108°, 156°
B) 48°, 60°, 120°, 132°
C) 52°, 60°, 122°, 126°
D) 60°, 60°, 120°, 120°

74. One fourth of one third of two fifth of a number is 15. What will be 40% of that number?

A) 120
B) 350
C) 270
D) 180

Scanned with CamScanner

75. The expression 86.04/4000 is equal to
A) 0.10215
B) 0.02151
C) 0.15201
D) 0.21015

76. A man sells two houses at the rate of Rs. 1.995 lakhs each. On one, he gains 5% and on other he loses 5%. His gain/loss percentage in the whole transaction is
A) Loss = 0.25%
B) Gain = 0.25%
C) Loss = 2.5%
D) Loss = 25%

77. A has to pay Rs. 220 to B after 1 year. B asks A to pay Rs. 110 in cash and defer the payment of Rs. 110 for 2 years. A agrees to it. If the rate of interest be 10% per annum, in this mode of payment.
A) There is no gain or loss to any one
B) A gains Rs. 7.34
C) A loses Rs. 7.34
D) A gains Rs. 11

78. Bombay Express left Delhi for Bombay at 14.30 hrs., travelling at a speed of 60km/h and Rajdhani Express left Delhi for Bombay on the same day at 16.30 hrs., travelling at a speed of 80kmph. How far away from Delhi will the two trains meet?
A) 120km
B) 360km
C) 480km
D) 500km

79. A and B can do piece of work in 72 days; B and C can do it in 120 days, A and C can do it in 90 days. In What time can A alone do it?
A) 150 days
B) 120 days
C) 100 days
D) 80 days

80. If $5x^2-13xy+6y^2 = 0$, then $x:y$ is :
A) 5:3 or 1:2
B) 3:5 or 2:1
C) 2:1 only
D) 5:3 only

(Set - A)

Scanned with CamScanner

81. If $pqr = 1, then \left[\frac{1}{1+p+q^{-1}} + \frac{1}{1+q+r^{-1}} + \frac{1}{1+r+p^{-1}}\right] = ?$

A) 0

B) $\frac{1}{pq}$

C) pq

D) 1

82. A certain sum of money at simple interest amounts to Rs. 1012 in 5/2 years and to Rs. 1067.20 in 4 years. The rate of interest per annum is

A) 2.5%

B) 3%

C) 4%

D) 5%

83. The linear equation 6x-12y=0 has

A) Unique solution

B) Two solutions

C) Infinite solutions

D) No solution

84.

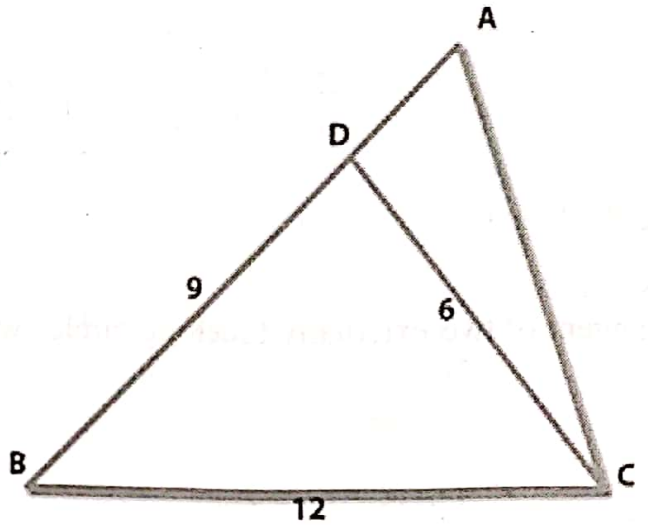

Consider triangle shown in figure where BC=12cm, DB=9cm, CD=6cm and $\angle BCD = \angle BAC$

What is ratio of perimeter of the triangle ADC to that of triangle BDC

A) 7:9

B) 8:9

C) 6:9

D) [illegible]

[P.T.O.

Scanned with CamScanner

85. A person standing on the bank of river finds that the angle of elevation of the top of a tower on the opposite bank is 45°, then which of the following statement is correct?

A) Breadth of a river is twice the height of the tower

B) Breadth of a river and the height of tower are the same

C) Breadth of a river is half of the height of the tower

D) Height of a tower is half of the breadth of river

86. If two circles $(x-1)^2+(y-3)^2=r^2$ and $(x)^2+(y)^2+8x+2y+8=0$ intersect in two distinct points, then

A) $2<r<8$

B) $r<2$

C) $r=8$

D) $r>2$

87. $\sqrt{\dfrac{9.5*0.0085*18.9}{0.0017*1.9*2.1}}$ is equal to

A) 0.15

B) 0.5

C) 15

D) 250

88. Find the length of the common tangent of two externally touching circles with radii 16cm and 9cm respectively.

A) 12 cm

B) 13 cm

C) 24 cm

D) 28 cm

Scanned with CamScanner

89.

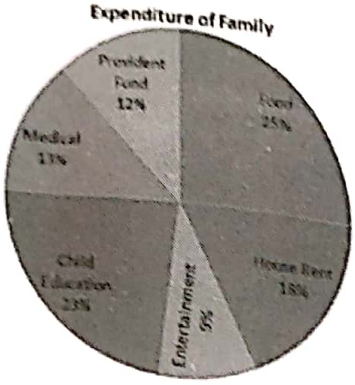

Directions: The pie chart given here represents the domestic expenditure of a family in percent. Study the chart and answer the following questions if the total monthly income of the family is Rs. 33,650.

The annual savings in the form of provident fund would be

A) 48456
B) 48540
C) 44856
D) 45480

90. Study the pattern:

$1 \times 8 + 1 = 9$
$12 \times 8 + 2 = 98$
$123 \times 8 + 3 = 987$
$1234 \times 8 + 4 = 9876$
$12345 \times 8 + 5 = 98765$

Write the answer for next two steps

A) 987653, 9876543
B) 987651, 9876542
C) 987650, 9876542
D) 987654, 9876543

91. What is the primary function of a Central Processing Unit (CPU)?

A) Storage of data
B) Execution of instructions
C) Display of graphics
D) Network communication

92. Which computer component is responsible for storing data in a long-term, non-volatile manner?

A) RAM
B) CPU
C) Hard Drive
D) Monitor

[P.T.O.

Scanned with CamScanner

93. What is the main function of an input device?
A) Display information
B) Process data
C) Enter data into the computer
D) Store data permanently

94. What is the purpose of an operating system?
A) To perform arithmetic calculations
B) To manage hardware resources and run applications
C) To display graphics
D) To store and retrieve data

95. Which type of software is designed to protect a computer from viruses and malware?
A) Word processor
B) Antivirus software
C) Web browser
D) Spreadsheet software

96. What is the primary function of a modem?
A) To display images on the screen
B) To provide power to the computer
C) To connect the computer to the internet
D) To store data

97. What is the purpose of random access memory (RAM) in a computer?
A) Long-term storage of data
B) Temporary storage of data and program instructions
C) Display of images
D) Data input through a keyboard

98. Which of the following is not an example of an output device?
A) Printer
B) Speaker
C) Monitor
D) Keyboard

99. Which of the following is not a high-level programming language?
A) Python
B) Assembly
C) Java
D) C++

Scanned with CamScanner

100. Which data structure uses the Last-In-First-Out (LIFO) principle?
A) Queue
B) Stack
C) Array
D) Linked List

101. What is the purpose of an algorithm in computer science?
A) To execute a program
B) To provide a step-by-step solution to a problem
C) To store data in memory
D) To create a user interface

102. Which programming paradigm is associated with objects that encapsulate data and behavior?
A) Procedural
B) Functional
C) Object-Oriented
D) Imperative

103. What is the binary equivalent of the hexadecimal number "1A"?
A) 1010
B) 10001
C) 1101
D) 11100

104. What is the purpose of a compiler in programming?
A) To execute the program
B) To convert source code into machine code
C) To debug the program
D) To manage memory allocation

105. What does HTML stand for in web development?
A) Hyperlink Text Markup Language
B) Hyper Text Management Language
C) Hyper Transfer Markup Language
D) HyperText Markup Language

106. Which of the following is not an input device?
A) Keyboard
B) Mouse
C) Printer
D) Scanner

Scanned with CamScanner

107. What type of software is responsible for managing hardware components and providing a user interface?
A) System software
B) Application software
C) Open-source software
D) Freeware

108. What is the primary characteristic of open-source software?
A) It is always free of charge.
B) The source code is freely available and can be modified
C) It is always developed by large corporations.
D) It is never used in commercial applications.

109. Which organization oversees the development of the open-source web browser Firefox?
A) Google
B) Mozilla Foundation
C) Microsoft
D) Apple

110. What is a primary key in MS Access?
A) A unique identifier for a record
B) A way to format text
C) A type of report
D) A form control

111. What does SQL stand for in the context of MS Access?
A) Structured Query Language
B) System Query Logic
C) Structured Query Logic
D) System Query Language

112. What is the term used for a single slide in a PowerPoint presentation?
A) Sheet
B) Frame
C) Slide
D) Card

113. What does PDF stand for?
A) Portable Document Format
B) Personal Document File
C) Print Document Format
D) Plain Document File

Scanned with CamScanner

114. What does URL stand for?
- A) Universal Resource Locator
- B) Uniform Resource Locator
- C) Universal Resource Link
- D) Uniform Resource Link

115. What does CC stand for in an email context?
- A) Carbon Copy
- B) Copy Content
- C) Confidential Copy
- D) Computer Copy

116. What is a computer virus?
- A) A type of computer hardware
- B) A software program designed to damage or infect computers
- C) A type of computer network
- D) A computer accessory

117. How do computer viruses typically spread?
- A) Through physical contact with infected computers
- B) Via email attachments, downloads, and infected files
- C) Through wireless networks only
- D) By overheating the computer's hardware

118. Which of the following is **NOT** a common objective of computer viruses?
- A) Stealing personal data
- B) Slowing down system performance
- C) Spreading awareness about online security
- D) Deleting or corrupting files

119. Which of the following is a well-known antivirus software developed by Symantec?
- A) Norton Antivirus
- B) McAfee Antivirus
- C) Avast Antivirus
- D) Avira Antivirus

120. Which feature in antivirus software is designed to protect against malicious websites and online threats?
- A) Firewall
- B) Parental controls
- C) Anti-phishing
- D) System optimization

Scanned with CamScanner